**Physics – Bridging work**

**Name:**

- Work through the test paper, answering what you can.
- Make a list of the things that you found difficult in the box.
- Research the areas that you found difficult
- Go back and complete the test paper.

Areas to research:

| **Question** | **Marks** |
|---|---|
| 1 | /5 |
| 2 | /6 |
| 3 | /10 |
| 4 | /8 |
| Motion total | /29 |
| 1 | /6 |
| 2 | /6 |
| 3 | /12 |
| Electricity total | /21 |
| Grand Total | /50 |
| % | |
| Grade<br>Ex/VG/G/R/Co | |

## Motion

**1**

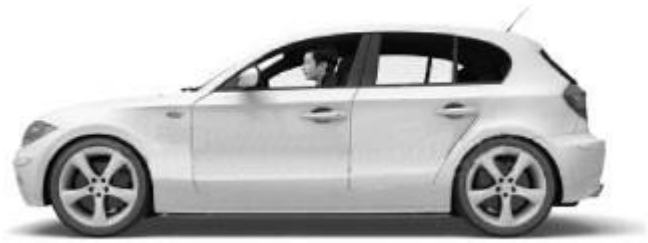

A car is travelling along a level road.

**a** The car travels at constant velocity. It covers 250 m in 40 s. Calculate the average velocity during this time.

(2 marks)

**b** The car now accelerates in a straight line.
Its average acceleration is 12 $m/s^2$.
Calculate the increase in velocity of the car in 4.0 s.

(3 marks)

**2**

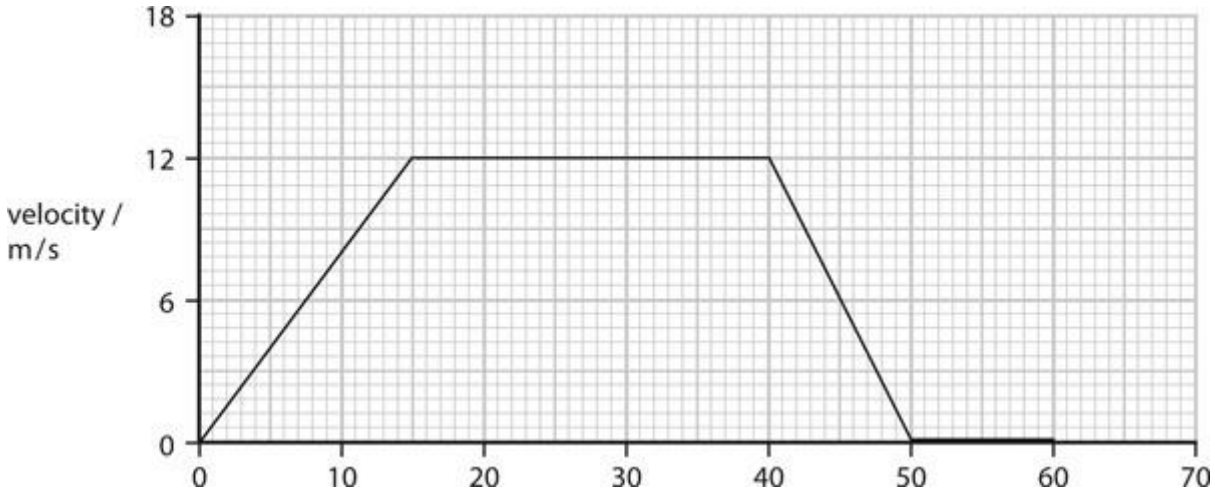

The graph shows a velocity-time graph for a cyclist over a time of 60 s.

**a** **i** When is the cyclist travelling with greatest velocity? Place a cross (☒) in the box next to your answer.

**A** for the first 15 seconds ☐

**B** between 15 and 40 second ☐

**C** between 40 and 50 seconds ☐

**D** for the last 10 seconds ☐

(1 mark)

**ii** Calculate how long the cyclist is stationary for in seconds.

(1 mark)

**iii** Calculate how far the cyclist travels in metres during the first 40 seconds.

(1 mark)

**b** A different cyclist accelerates for 8 s. During this time they accelerate from 3 m/s to 14.2 m/s.

Calculate the acceleration during this time. (3 marks)

**3**

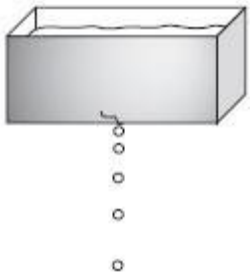

A water tank drips water.

**a** Scientists could use four quantities to describe the movement of the water drops.

Three of these quantities are vectors.

The other quantity is a scalar.

| acceleration | force | mass | velocity |
|---|---|---|---|

**i** Complete the sentence by putting a cross (☒) in the box next to your answer.

The scalar quantity is…

**A** acceleration ☐

**B** force ☐

**C** mass ☐

**D** velocity ☐

(1 mark)

**iii** State any vector quantity **not** listed above.

(1 mark)

**iv** Complete the following sentence using one of the quantities from the word box above.

In a vacuum, all bodies falling towards the Earth's surface have the same

_____.

(1 mark)

**b** The mass of one water drop is 0.00008 kg.
Calculate its weight in Newtons.
(Gravitational field strength is 10 N/kg)

(2 marks)

**c** The water drop falls to the ground, 13 m below, in 1.7 s.
Calculate the average speed in m/s of the drop while it is falling.

(2 marks)

**d** Assuming the droplet starts at rest calculate the velocity just before it hits the ground. Ignore air resistance.
($g = 10 m/s^2$)

(3 marks)

**4**

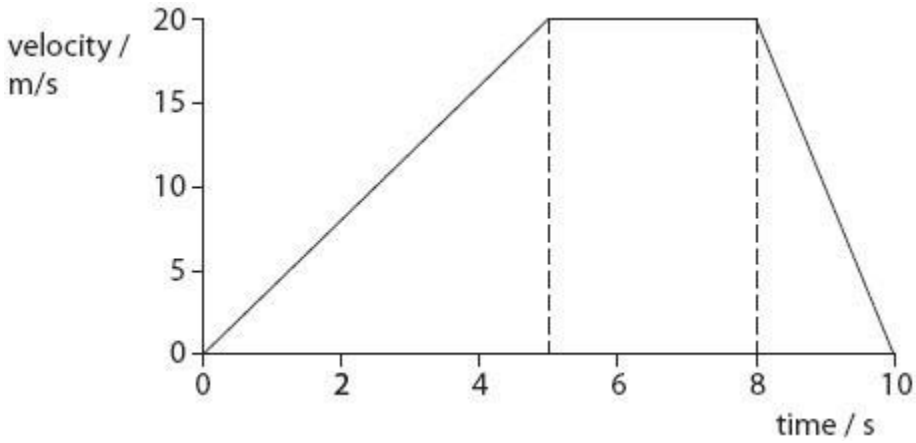

The graph shows how the velocity of a small car changes with time.

**a** Use the graph to estimate the velocity of the car at three seconds.

(1 mark)

**b** Calculate the acceleration in $m/s^2$ of the car when it is speeding up.

(2 marks)

**c** Explain why the units of acceleration are $m/s^2$.

(2 marks)

**d** Show that the car travels further at a constant velocity than it does when it is slowing down.

(3 marks)

## Electricity

**1)**

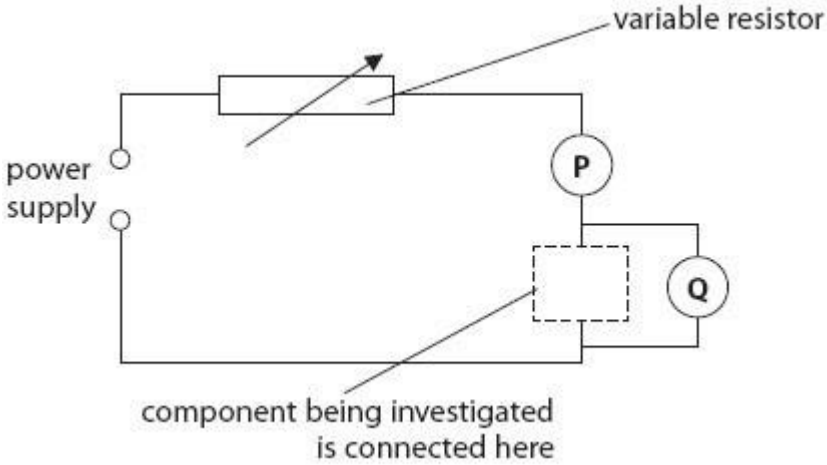

Some students investigate the electrical resistance of different components using this circuit.

**a)** Which row of the table is correct for both meters P and Q? Place a cross (☒) in the box next to your answer.

| | meter P is | meter Q is |
|---|---|---|
| **i)** ☐ | an ammeter | an ammeter |
| **ii)** ☐ | an ammeter | a voltmeter |
| **iii)** ☐ | a voltmeter | a voltmeter |
| **iv)** ☐ | a voltmeter | an ammeter |

(1 mark)

**b)** One of the components being investigated is a 12 ohm resistor.
When it is in the circuit, the ammeter reading is 0.50 A.
Calculate the voltmeter reading.

(2 marks)

**c)** The students reduce the resistance of the variable resistor.
State what happens to the readings on each of the meters P and Q. Explain what happens to P.

(2 marks)

**d)** The students then reduce the voltage of the power supply. State what happens to the current in the circuit.

(1 mark)

**2)**

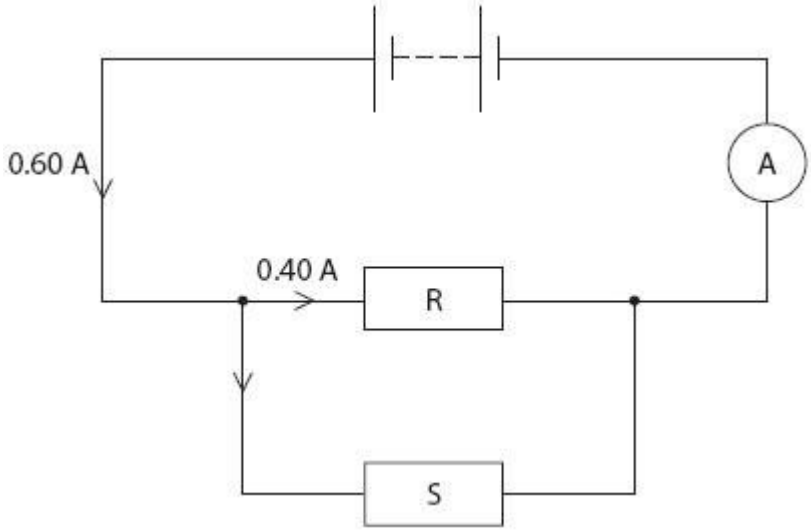

**a** The diagram shows an electric circuit with two resistors, R and S.

**i** R has a resistance of 11 ohms.
Calculate the potential difference across R.

(2 marks)

**ii** Use information from the diagram to calculate the current in S.

(1 mark)

**iii** Calculate the resistance of S.

(2 marks)

**b** Complete the sentence by putting a cross (☒) in the box next to your answer.

A student wants to measure the battery voltage with a voltmeter. The voltmeter should be placed…

**(1)** in series with the battery ☐

**(2)** in parallel with the battery ☐

**(3)** in parallel with the ammeter ☐

**(4)** in series with either resistor R or S ☐

(1 mark)

**3)**

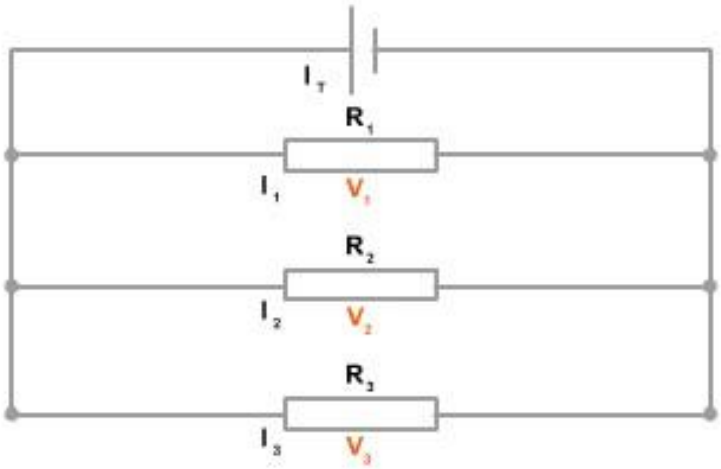

The diagram shows an electric circuit with three resistors, $R_1$, $R_2$ and $R_3$.

**a)** **i** $R_1$ has a resistance of 5 ohms. The current flowing in it is 2A. Show that the potential difference across $R_1$ is 10V.

(2 marks)

**ii** State the voltage provided by the battery

(1 mark)

**b) i** The resistance of $R_2$ is 10 ohms and $R_3$ is 4 ohms. Calculate the current flowing in $R_2$

**ii)** Calculate the current flowing in $R_3$

**iii)** Calculate the current flowing through the battery.

(4 marks)

**ii** Calculate the combined resistance of $R_1$, $R_2$ and $R_3$ in this arrangement.

(2 marks)

-End of assessment-